Blowers Green Primary: School at Home *Year 4*

Thursday 25th June 2020

E-mail: yearfour@blowers.dudley.sch.uk

Hi Class 4,

I hope you are all keeping safe and well.

Shall we get started with our home learning for today!? As always, if you have any problems just email: yearfour@blowers.dudley.sch.uk and I will be happy to help!

Mrs Ghent
P.S

Remember, to keep practising your times tables up to 12x AND you also have your challenges to work on too!

Subject	Task	Link/Resources
Literacy	Task 1: Spellings	Your next lot of spellings to practise! Remember to continue to practise and learn all spellings that have been given to you so far including this new list of spellings too: 1.) Though 2.) Although 3.) Thought 4.) Through 5.) Various 6.) Weight 7.) Woman 8.) Women 9.) Naughty 10.) Minute Use your *Blue Home Learning Book* to practise. Remember at the end of the week we will have a mini-spelling test on these spellings!
Numeracy	Task 1: Let's keep our scores up on Times Table Rock Stars – can you answer each question in less than 6 seconds? Once you have	Log-in to Times Table Rock Stars using: https://ttrockstars.com/ and your Username and Password which we stuck on the front cover of your *Blue Home Learning Book.* Remember, we can log on too in order to see how

	practised by yourself – can you then challenge a friend to a match in **Rock Slam** by simply clicking on their name or class.	you are doing!
	Task 2: See below – **Maths Mat** Complete the questions below. Can you complete all the questions?	**Maths Activity Mat** Complete the questions below. Can you complete all the questions correctly?
PE	Morning Workout!	Today we are going to join in with the fitness work out by Joe Wicks. If you miss the live workout this morning, don't worry, you can do this one instead: https://www.youtube.com/watch?v=XwD23OPFnwE

Numeracy Task 2:

Maths Activity Mat

Section 1
Mentally, solve these calculations:

530 – 300 = ☐

179 + 600 = ☐

245 + 20 = ☐

904 – 700 = ☐

Section 2
There are 55 people at a conference meeting. If the chairs are organised into five rows, how many chairs are in each row?

☐

Section 3
Calculate

4 × 12 = ☐

12 × 6 = ☐

96 ÷ 12 = ☐

84 ÷ 12 = ☐

Section 4
A cake is cut into 15 slices. If one third is eaten, how many slices would that be?

☐

Section 5
Complete the calculation.

Change these amounts to pounds and pence.

148p ☐

32p ☐

709p ☐

Section 6
Complete the calculation.

£9.54
+ £2.37
_____

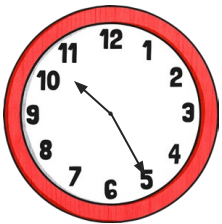

Section 7
Write the time in 12-hour digital notation.

afternoon

☐

Section 8
Fill in the missing word.

A ☐ has four equal sides and no right angle.